Valentine's Day Math Activities

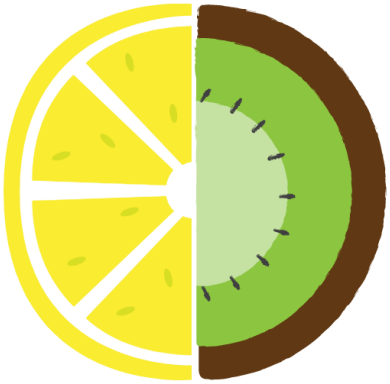

www.lemonandkiwidesigns.com

How Many Are There?

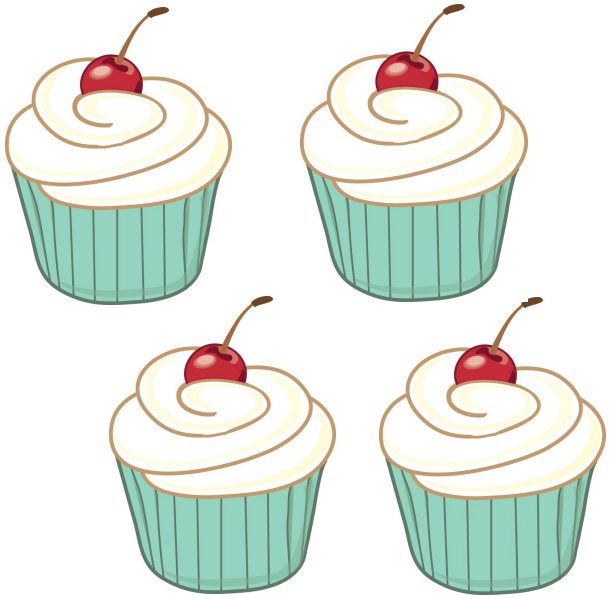

4 3 5

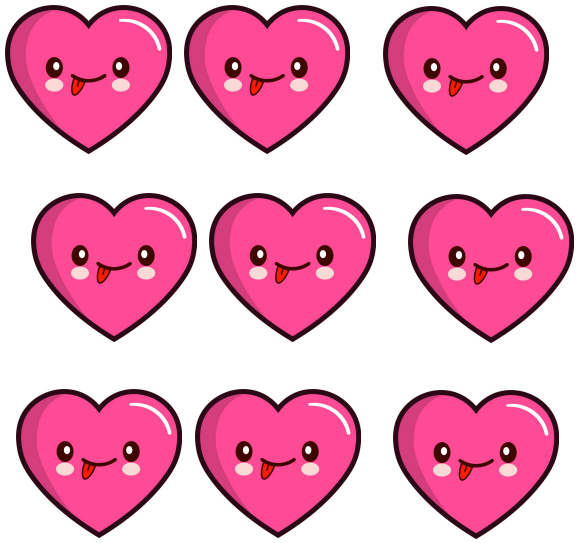

7 9 8

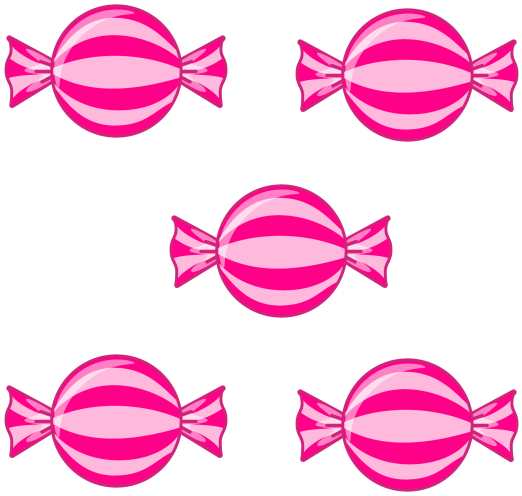

5 7 6

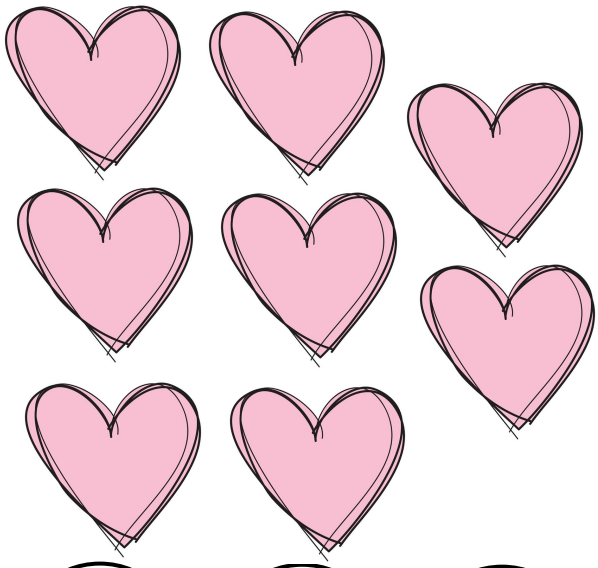

7 8 9

www.lemonandkiwidesigns.com

Valentines' Math Puzzle

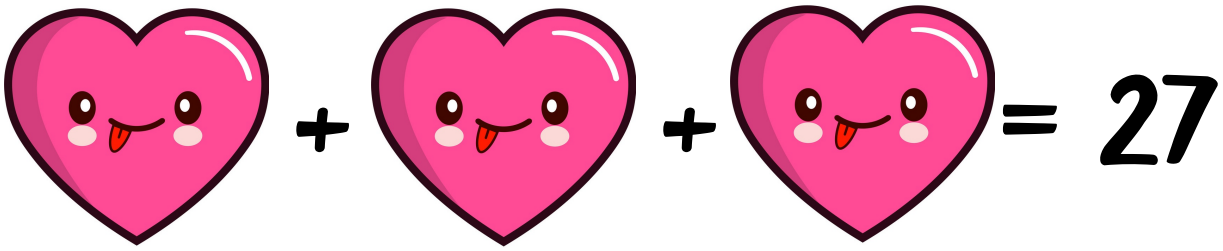

Use your math skills to find the value of each symbol and the "?"

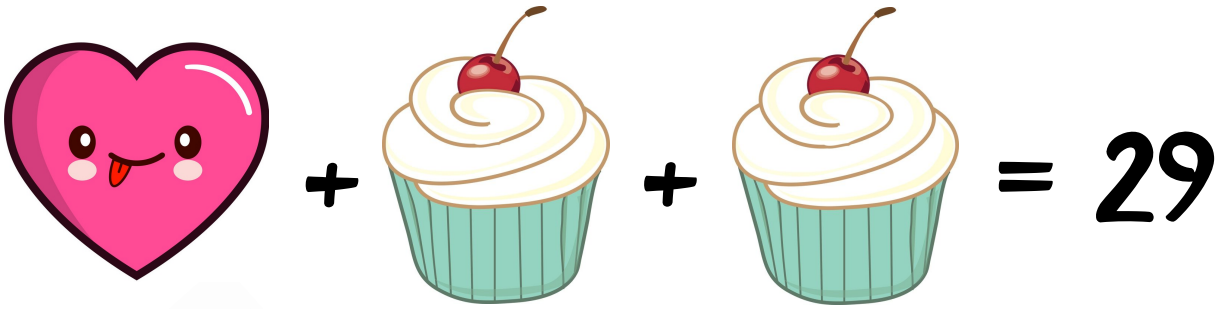

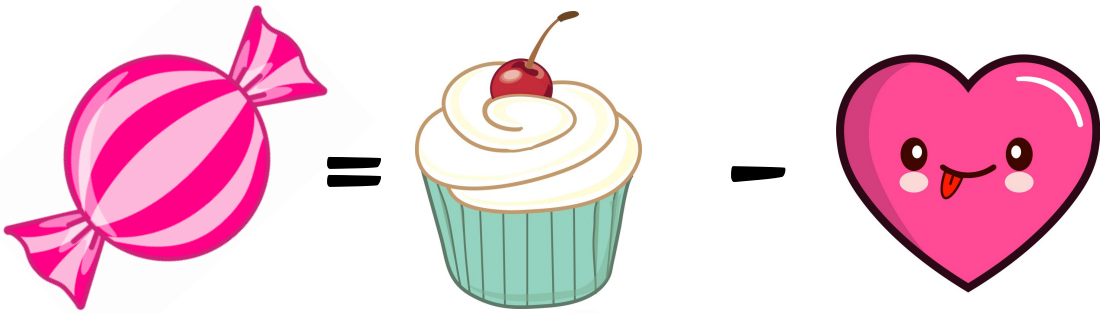

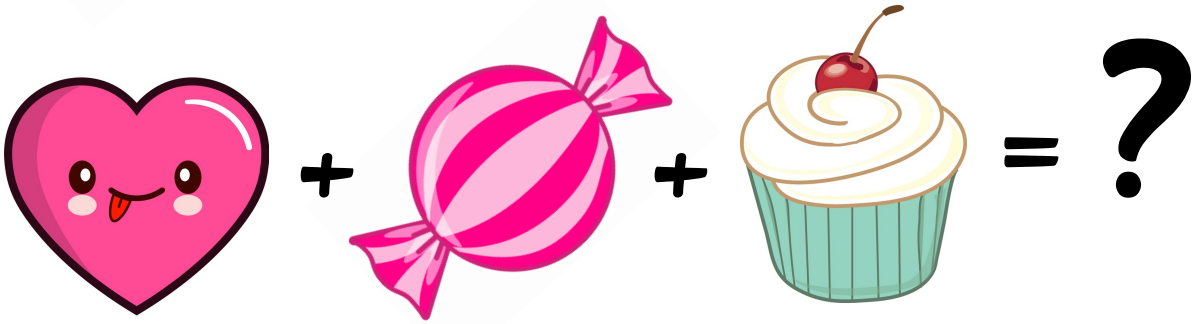

Write your answers:

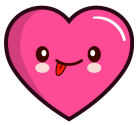 =	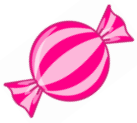 =	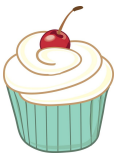 =

In Between Hearts

2	3	4
7		9
13		15
22		24
68		70

www.lemonandkiwidesigns.com

Number Comparisons

Greater Than >, Less Than <, Or Equal To =

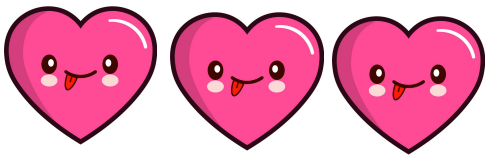 3	>	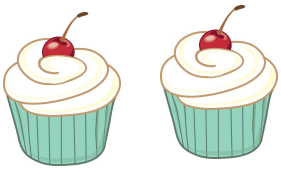 2
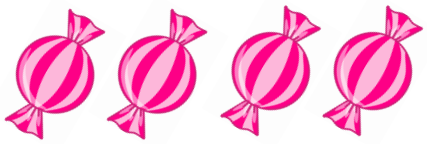		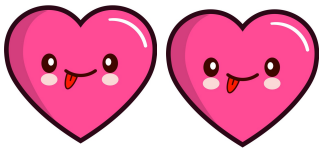
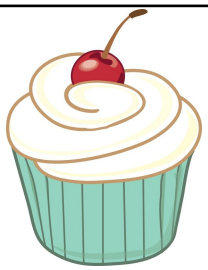		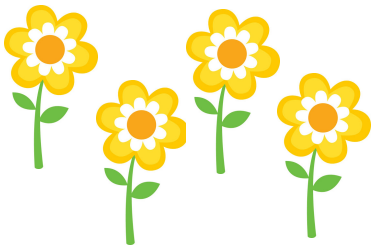
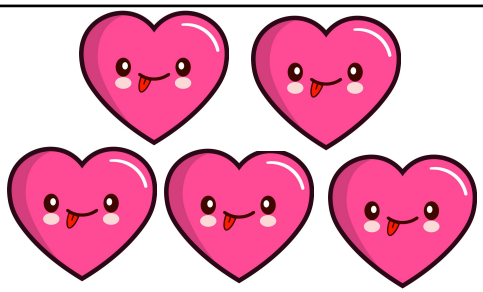		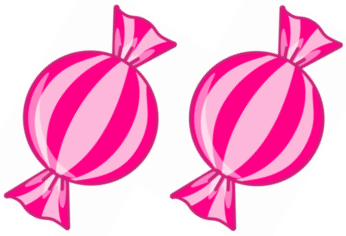
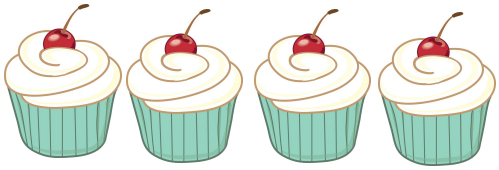		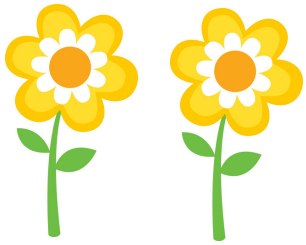
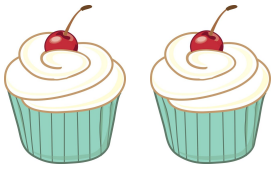		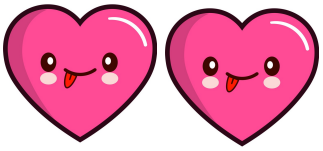

Color by Number Valentine's Hearts

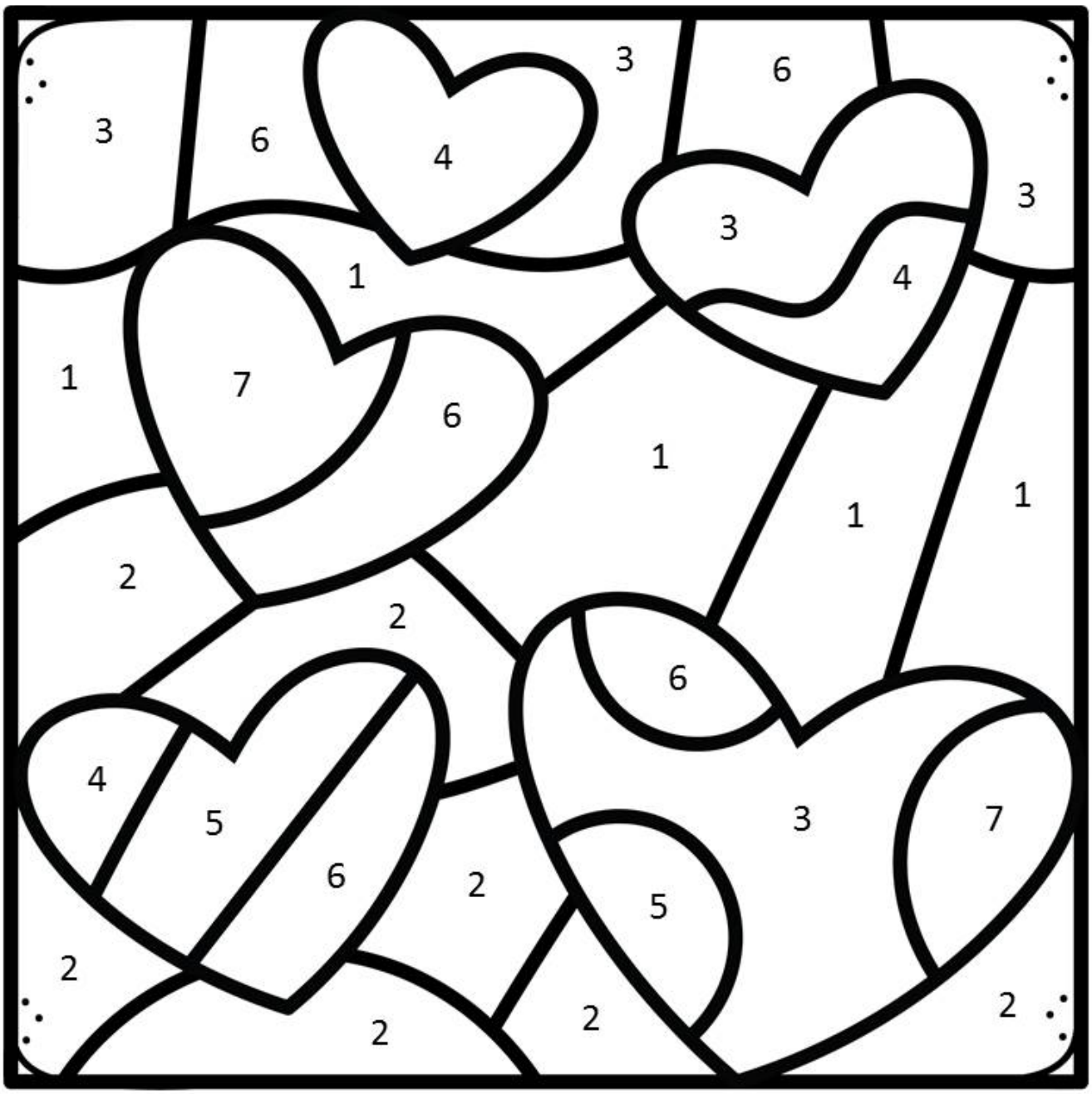

1 – Blue 2 – Green 3 – Red 4– Purple
5 – Orange 6 – Pink 7 – Yellow

www.lemonandkiwidesigns.com

Valentine's Day Number Tracing

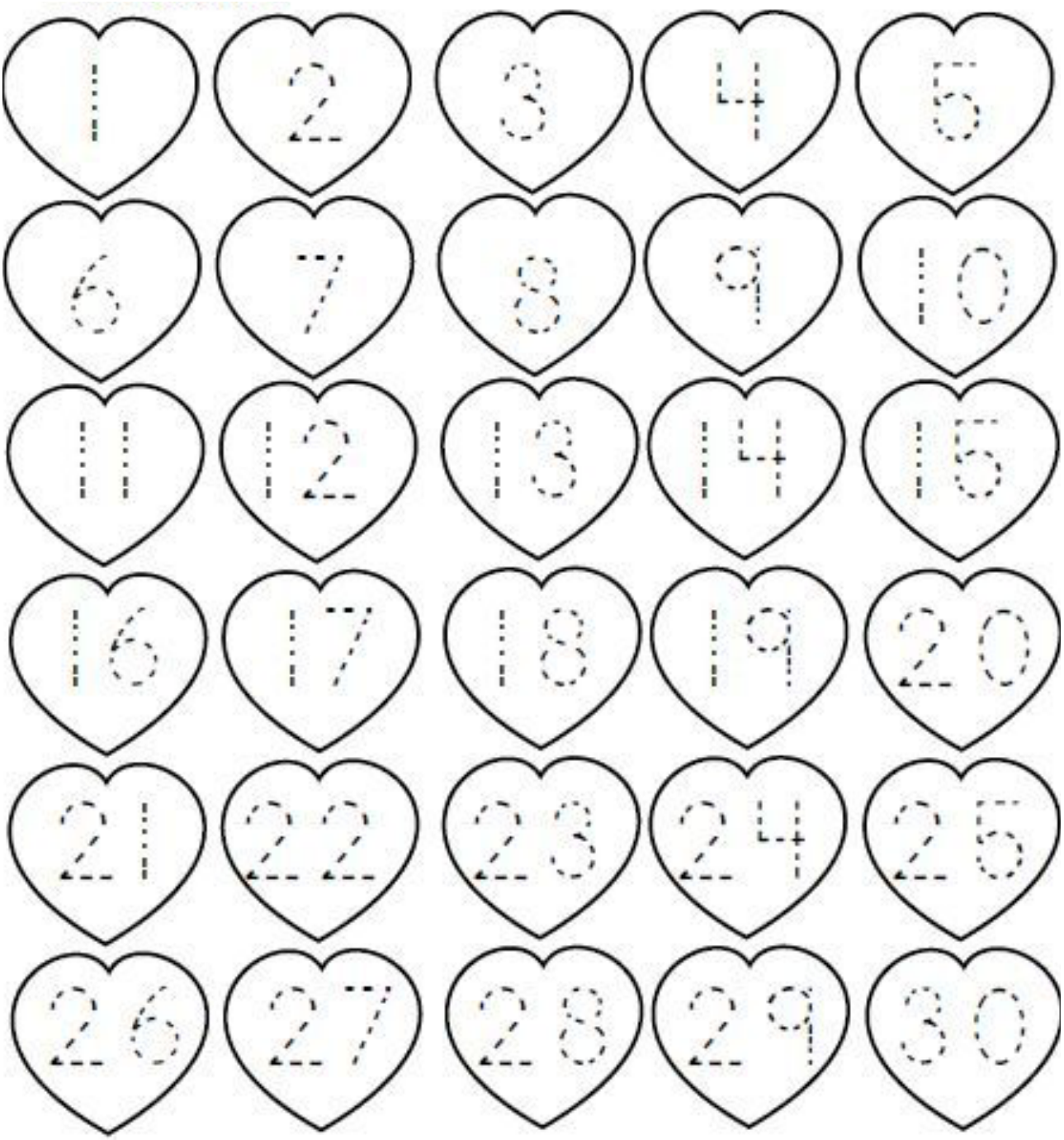

www.lemonandkiwidesigns.com

Valentine's Day Math Puzzle

Find the value of each icon in the multiplication table below:

		2	
	1		
	3		9
		12	

Valentine's Day Roll & Cover

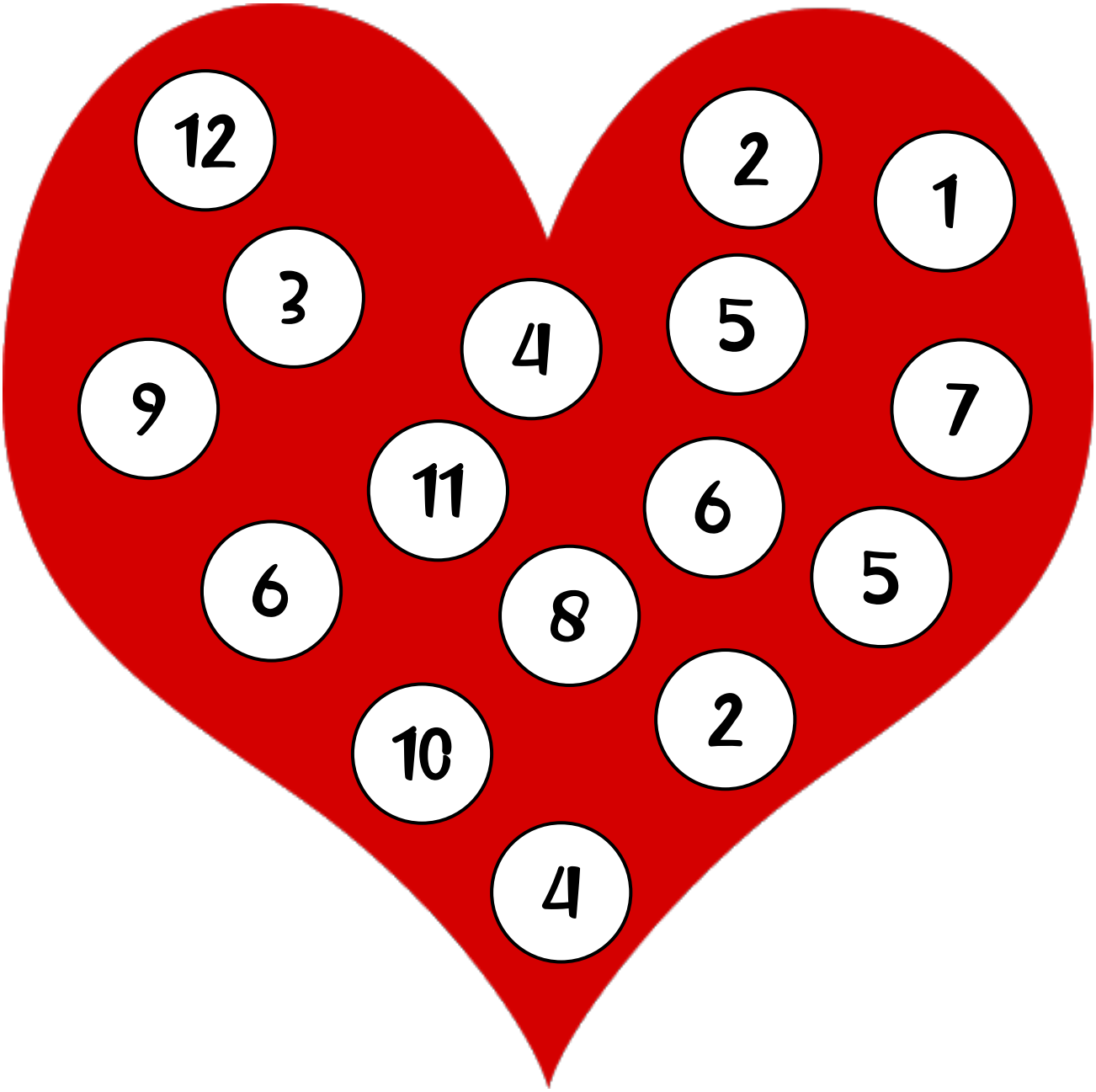

Roll a pair of dice and color in the corresponding number until the entire heart is filled.

www.lemonandkiwidesigns.com

Hearts Addition

2 + 6 = 8

7 + 13 =

5 + 9 =

8 + 7 =

6 + 4 =

www.lemonandkiwidesigns.com

COLOR BY NUMBER

Solve the simple sums and then color in the picture using the key given

3 yellow 4 pink 5 red 6 blue

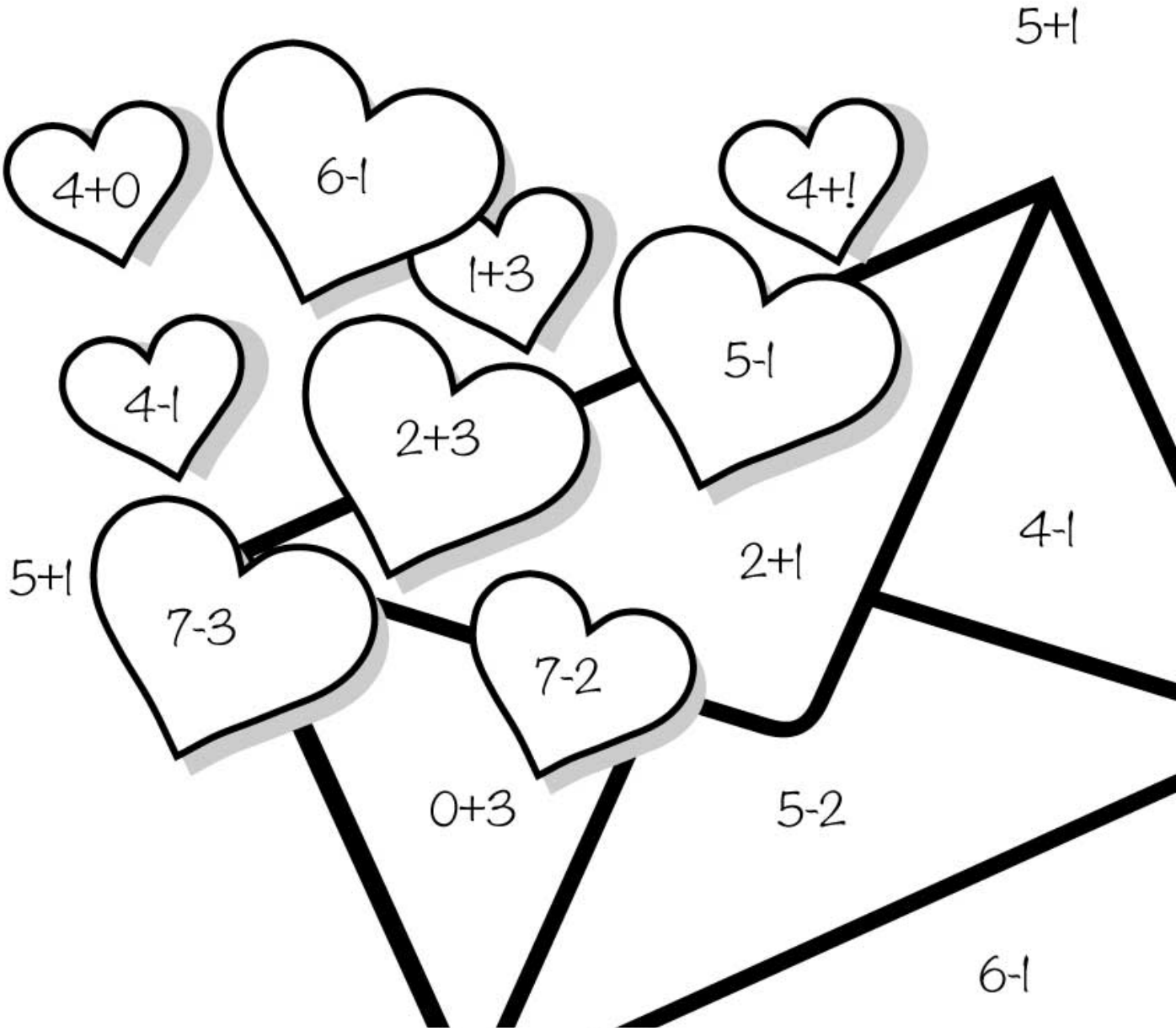

www.lemonandkiwidesigns.com

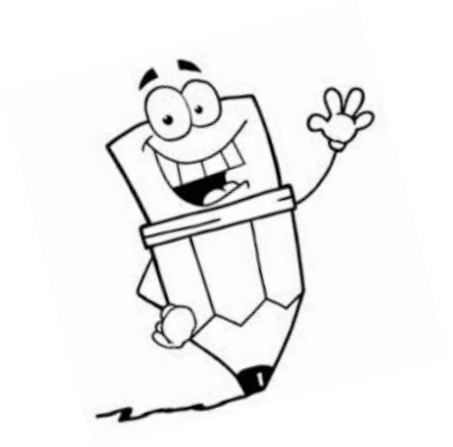

This free activity book was designed by Lemon & Kiwi Designs.